



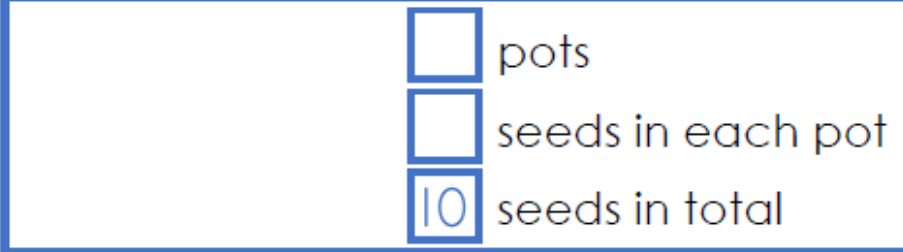
4 pots
2 seeds in each pot
8 seeds in total



3 pots
3 seeds in each pot
9 seeds in total



1 pots
6 seeds in each pot
6 seeds in total



10 pots
10 seeds in each pot
100 seeds in total

For each one:

- draw an array
- write the repeated addition sentence
- write the multiplication sentence